Name: _____

Decimals: Hundredths and Tenths

Write the decimal <u>and</u> the fraction of each shaded part.

a.

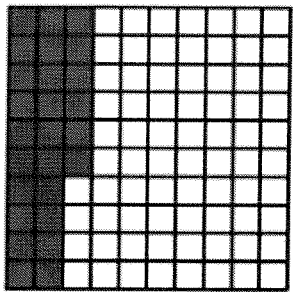

_____

b.

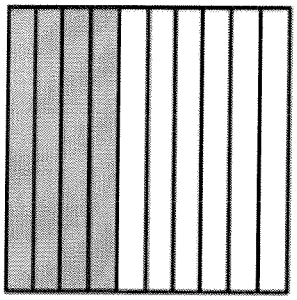

_____

c.

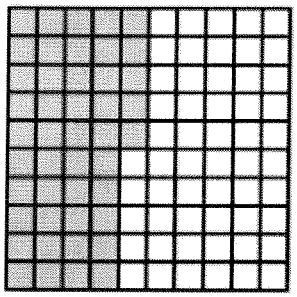

_____

d.

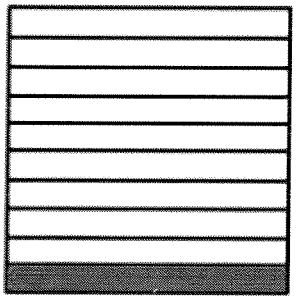

_____

e.

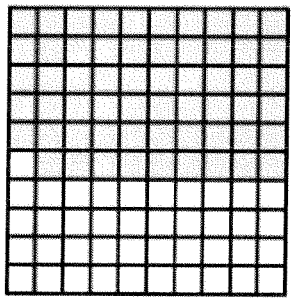

_____

f.

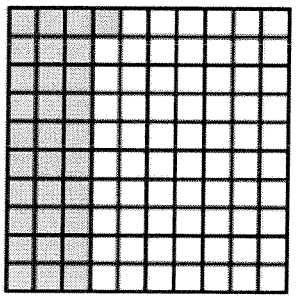

_____

g.

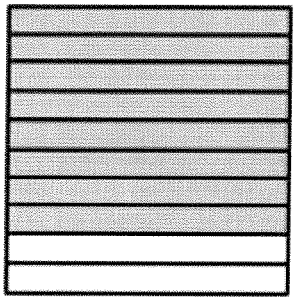

_____

h.

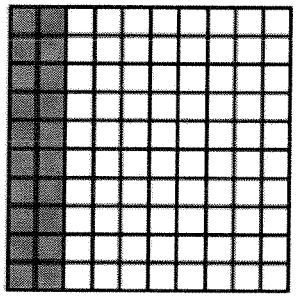

_____

i.

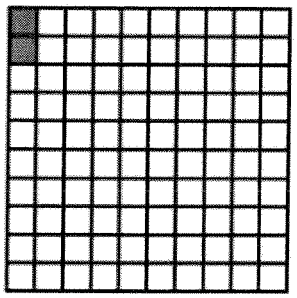

_____

j.

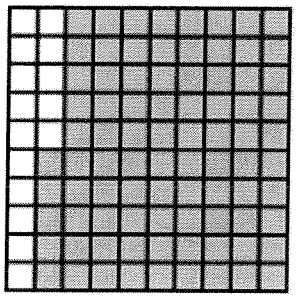

_____

k.

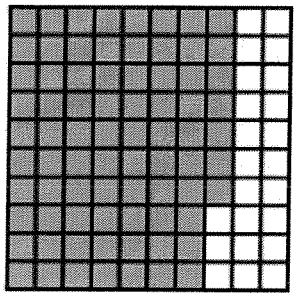

_____

l.

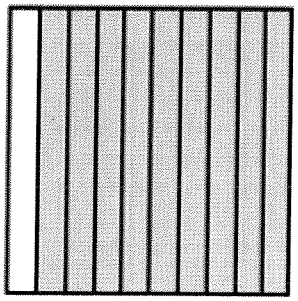

_____